Name: Period: Date:

Practice Worksheet/ Trig Ratios on the Unit Circle

Find the exact value of the trig ratio <u>without using a calculator</u>. You must show work that supports your answers.

1. $\sin -1320^\circ$	**2.** $\tan 930^\circ$	**3.** $\cos -405^\circ$
4. $\cot -240^\circ$	**5.** $\sec 1305^\circ$	**6.** $\csc 630^\circ$
7. $\cos -\frac{16\pi}{3}$	**8.** $\sin \frac{47\pi}{6}$	**9.** $\sec \frac{29\pi}{6}$
10. $\csc -\frac{31\pi}{6}$	**11.** $\tan -\frac{17\pi}{4}$	**12.** $\cot \frac{38\pi}{4}$